Draw the Bar Lines

Name_____

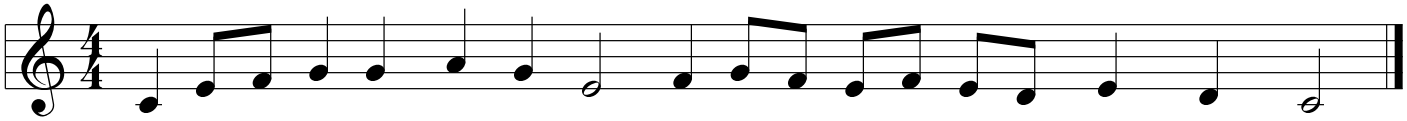

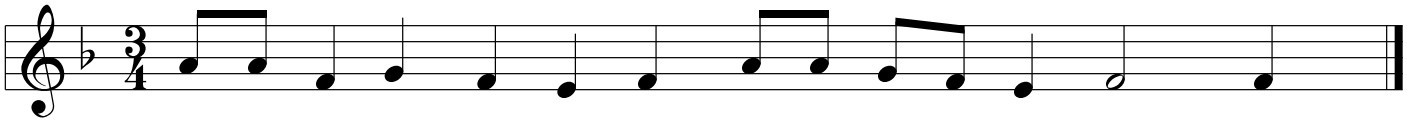

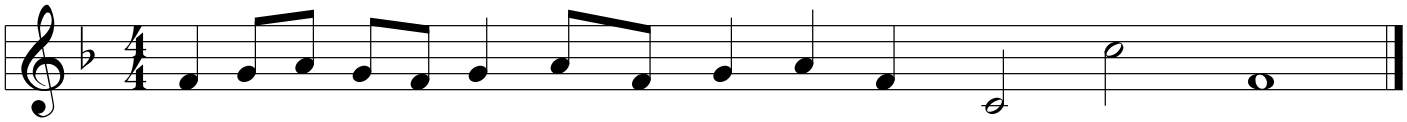

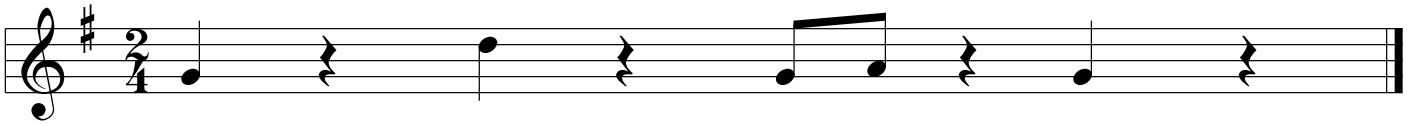

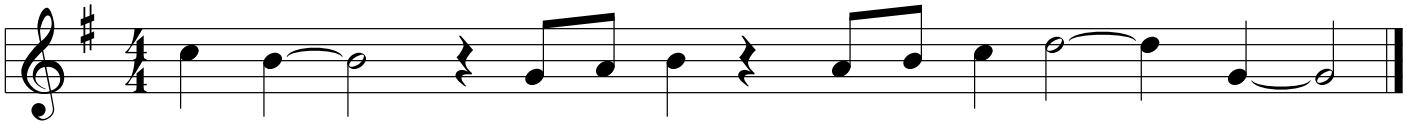

For each line of music, draw the bar lines.

Draw the Bar Lines

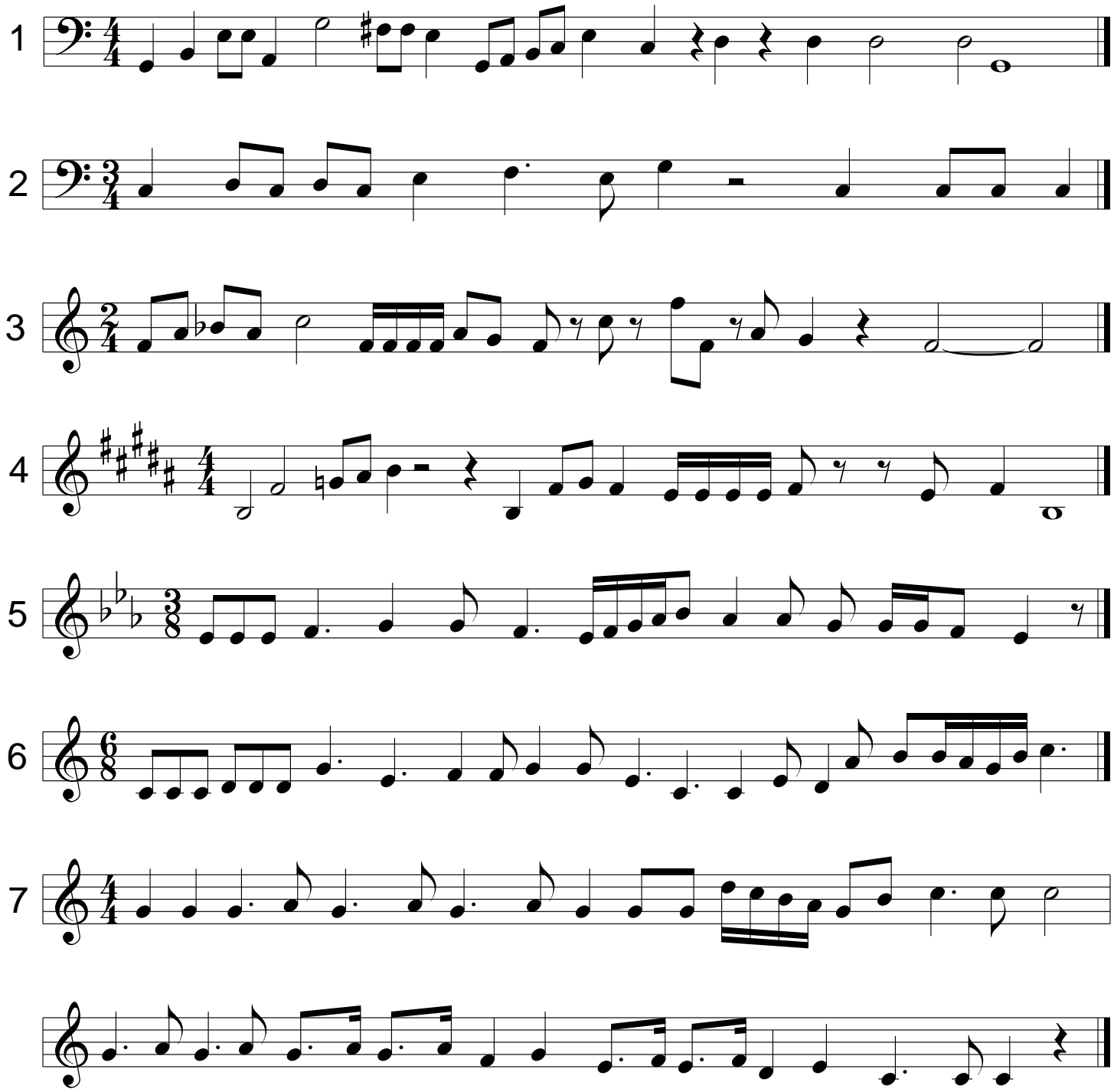

Name _____

Draw the Bar Lines

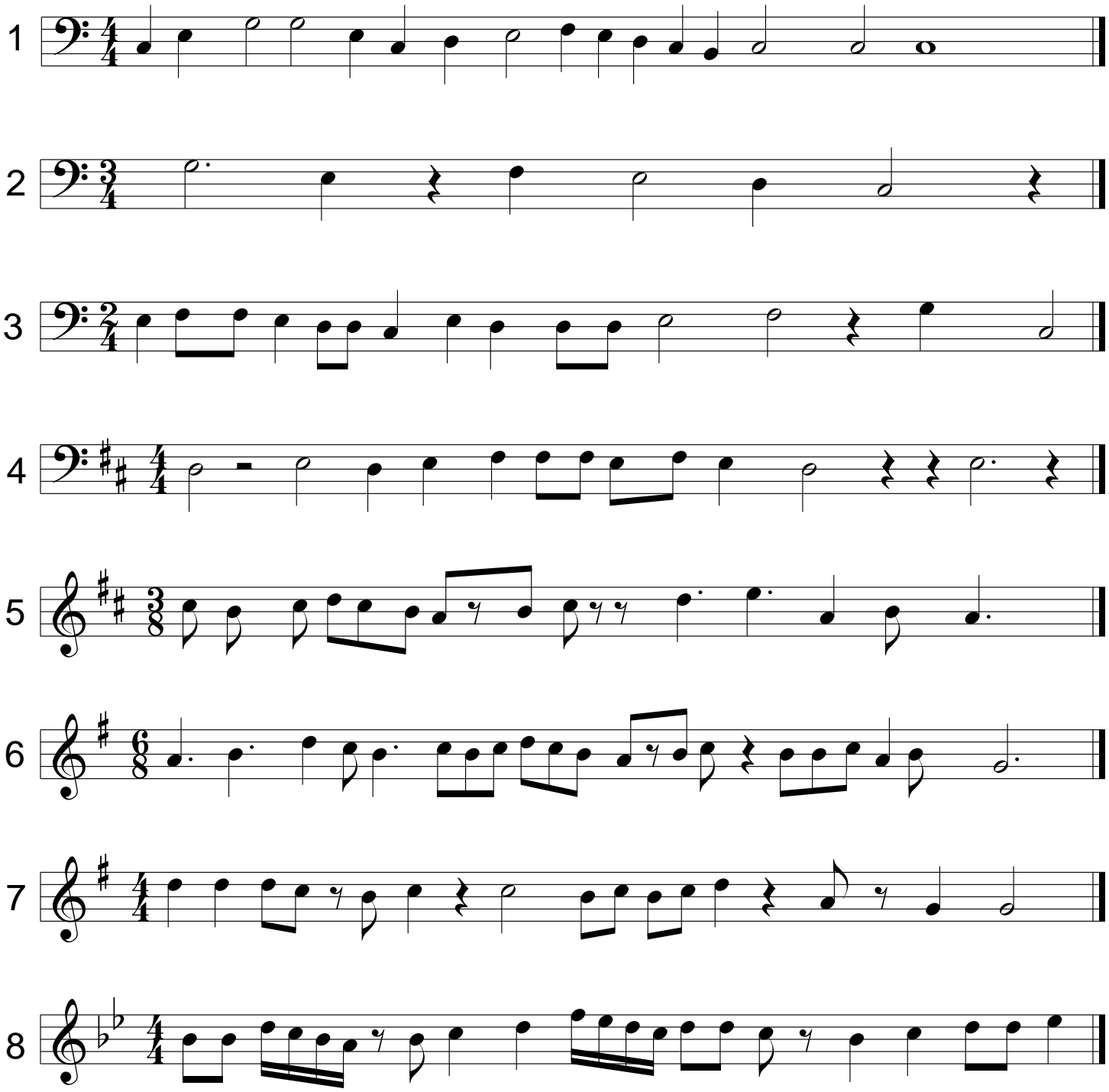

Name _____

Date _____

Draw the Bar lines:

Name_____

1)

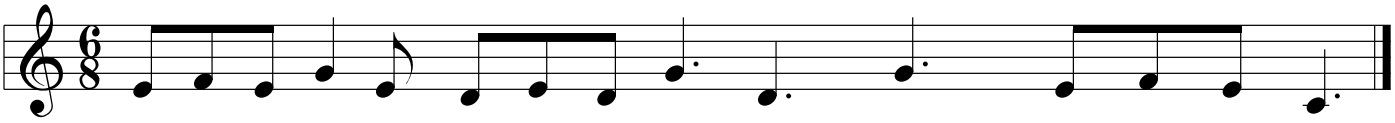

2)

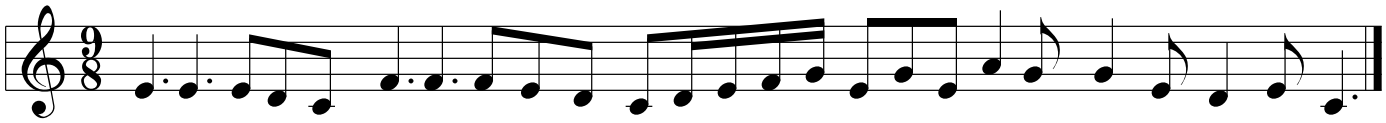

3)

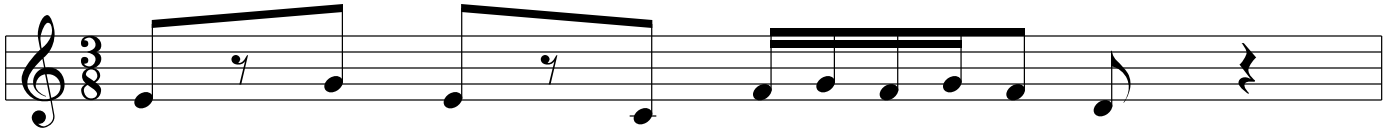

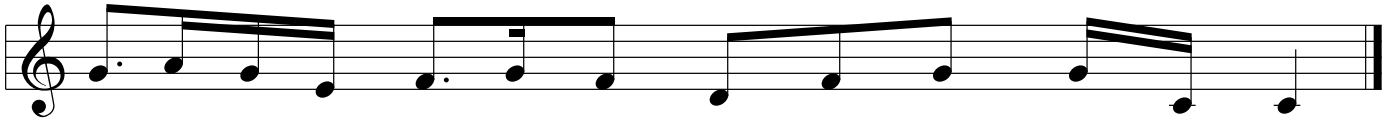

Draw the Bar Lines

Decide on the meter signature (if missing)

Draw the bar lines

Is it $\frac{3}{4}$ or $\frac{6}{8}$?

Name_____

1)

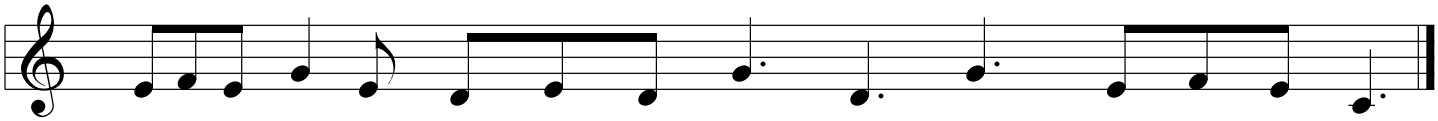

2)

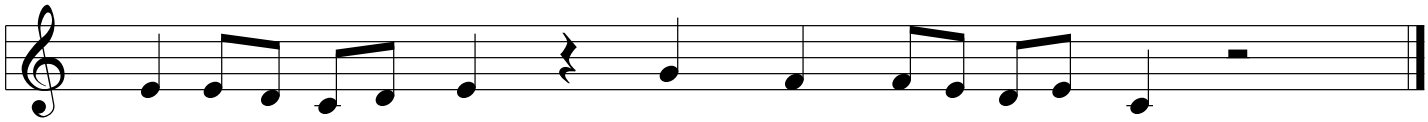

3)

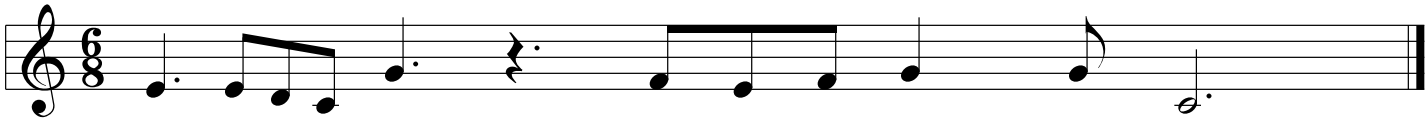

4)

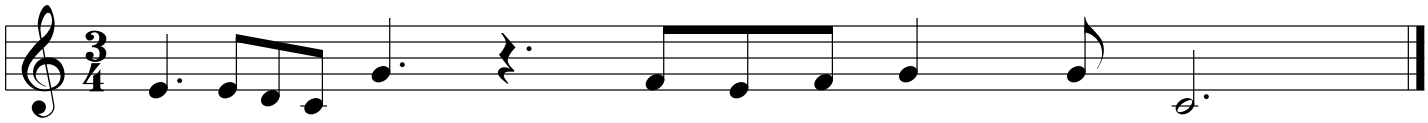

5)

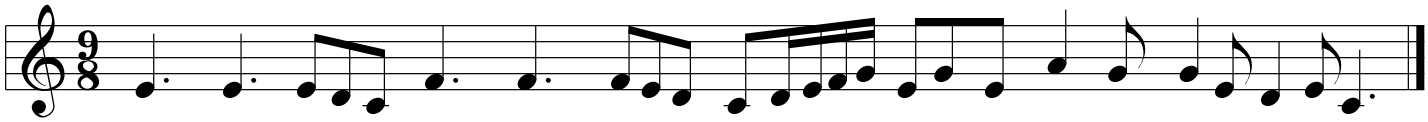

6)

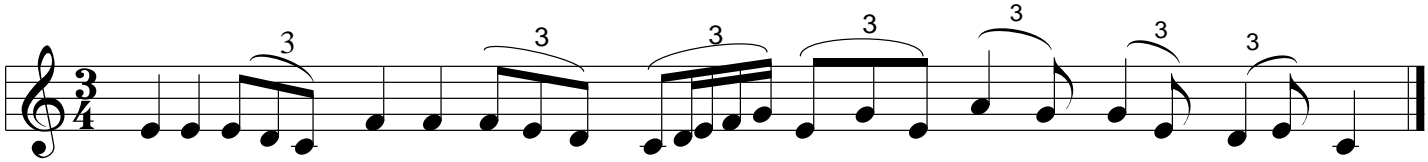